Name: _____

Fraction of a Group

Write the fraction of the shaded area in each group.

a.

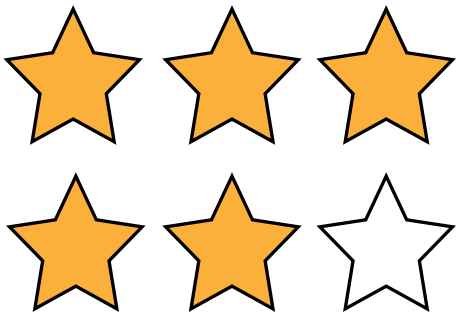

_____

b.

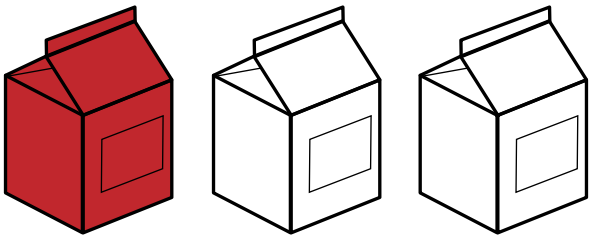

_____

c.

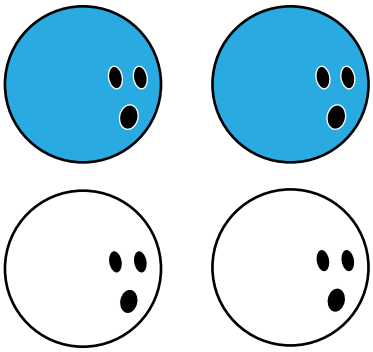

_____

d.

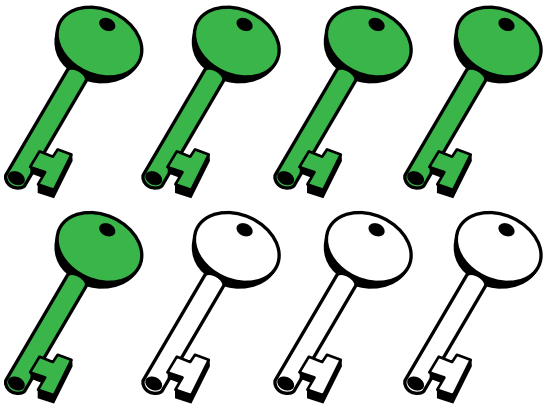

_____

e.

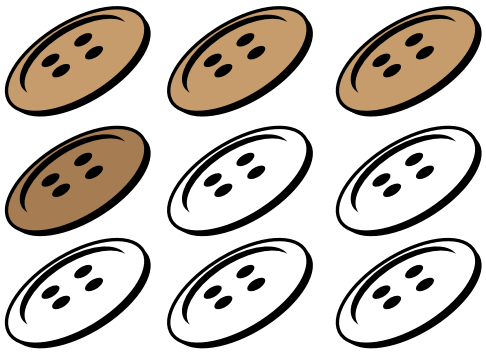

_____

f.

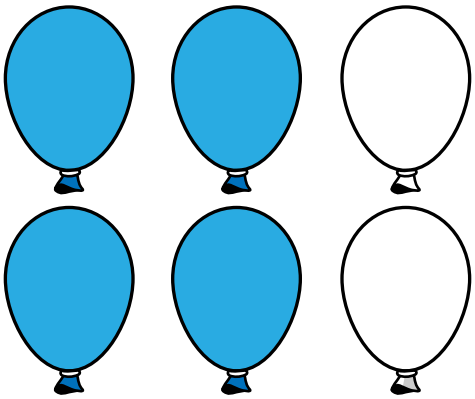

_____